Quiz: Electrophysiology

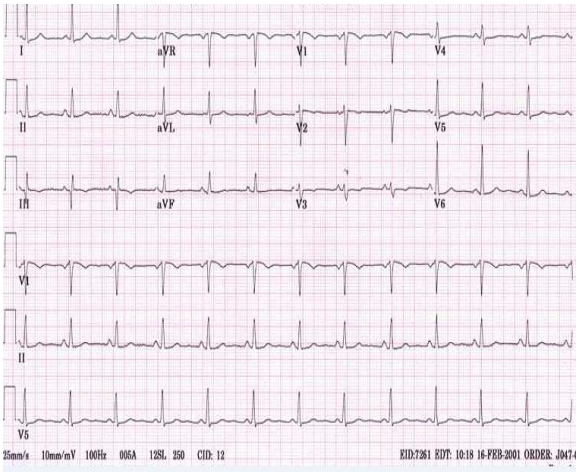

Figure 1. Twelve-lead resting ECG (paper speed 25 mm/s) showing normal sinus rhythm with a short PQ interval, but there is no clear "Delta" wave in any lead

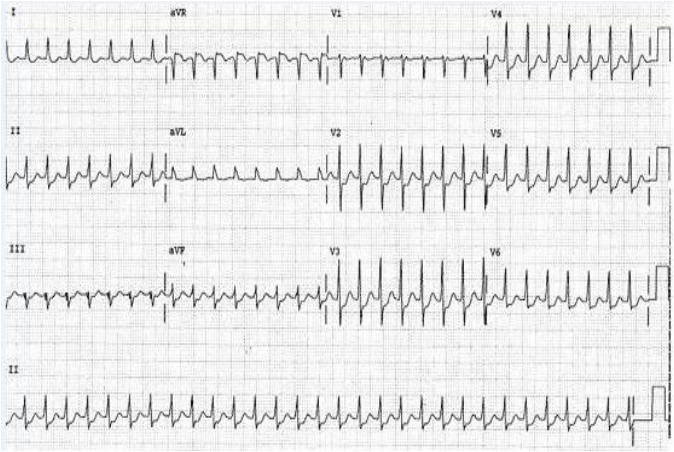

Figure 2.Twelve-lead ECG taken during supraventricular tachycardia (paper speed 25 mm/s)

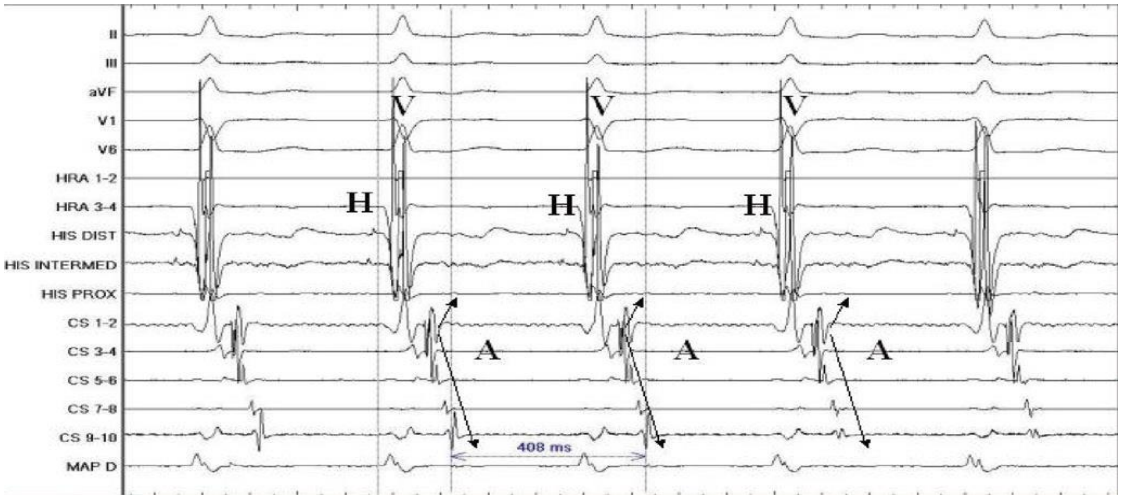

Figure 3. Intracardiac recordings taken during the electrophysiology study (paper speed 100 mm/s)
Five surface ECG (I,II,III,AVF, V1,V2)/ HRA in the right ventricle, HIS bundle region (HISd,HISi,HISp)/ Decapolar CS cathether (CS 1-2 is the distal pole)/ MAPd bipolar recording from the mapping catheter, MAPd located in the anterior part of the mitral valve

What are the likely possibilities?

A. AVNRT
B. Concealed left accessory pathway
C. Right-sided accessory pathway
D. Atrial flutter with 1:1 conduction

Ayan Abdrakhmanov, Zhandos Esilbayev
Department of Interventional Arrhythmology
National Research Cardiac Surgery Center
Nur-Sultan, Kazakhstan

Peer-review: Internal
Authorship: A.A. and Z.E. equally contributed to preparation of quiz
Conflict of interest: None to declare
Acknowledgement and funding: None to declare

Address for Correspondence: Ayan Abdrakhmanov, Department of Interventional Arrhythmology, National Research Cardiac Surgery Center Nur-Sultan, Kazakhstan, Email: ayan-3@mail.ru
Received 24.01.2019 **Accepted:** 25.01.2019
Copyright © 2019 Heart, Vessels and Transplantation
doi: 10.24969/hvt.2019.131