Heart, Vessels and Transplantation 2021; 5: 37-38.
Doi: 10.24969/hvt.2021.239

# Quiz - Electrocardiography

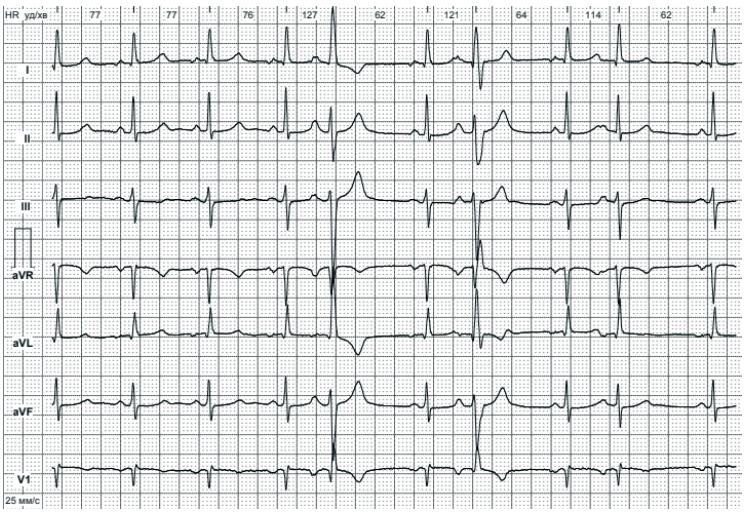

**Figure 1. Electrocardiogram 1**

Female, 74 years, complains on "irregular heart beat", episodic lightheadedness and lethargy.

A 7-lead Holter was recorded. Symptoms occurred in the evening hours while at rest, the corresponding tracings are displayed in Figures 1 and 2. Speed of the recording – 25 mm/s.

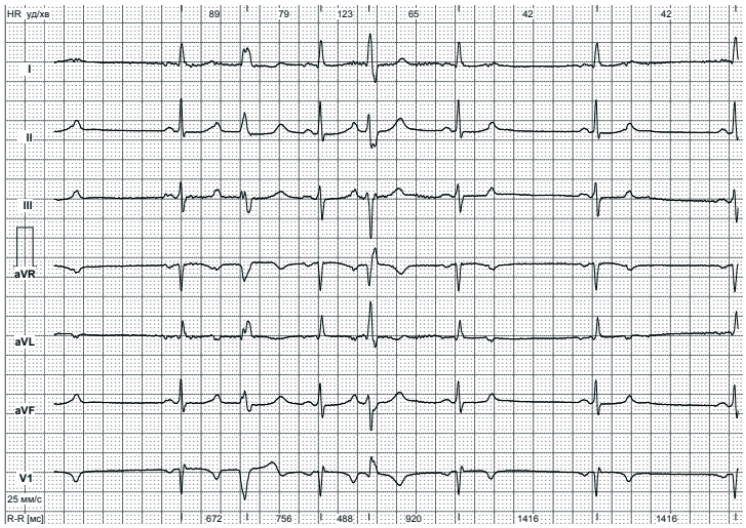


**Figure 2. Electrocardiogram 2**

**Address for correspondence:** Mykhaylo Sorokivskyy, Danylo Halytsky Lviv National Medical University, Ukraine
Phone: +380677837830 Email: msorokivskyy1@gmail.com
**Received:** 29.11.2020 **Revised:** 19.01.2021 **Accepted:** 20.01.2021
**Copyright ©2021 Heart, Vessels and Transplantation**

**Please choose ALL descriptions which can be detected on this ECG:**

1. Sinus bradycardia
2. Sinoatrial block, second degree type II
3. Prolonged PQ interval
4. Multifocal ventricular extrasystoles
5. Atrial bigeminy
6. Ventricular bigeminy
7. Blocked atrial extrasystoles
8. Aberrant conduction
9. Tachycardia-bradycardia syndrome
10. AV block II

Mykhaylo Sorokivskyy, Rostyslav Kovalchuk, Volodymyr Kulish

Danylo Halytsky Lviv National Medical University, Lviv. Ukraine

**Ethics:** A patient`s consent was obtained for all procedures.

**Peer-review:** Internal and external

**Conflict of interest:** None to declare

**Authorship:** M.S., R.K., V.K. equally contributed to preparation of manuscript and fulfilled authorship criteria

**Acknowledgement and funding:** None to declare

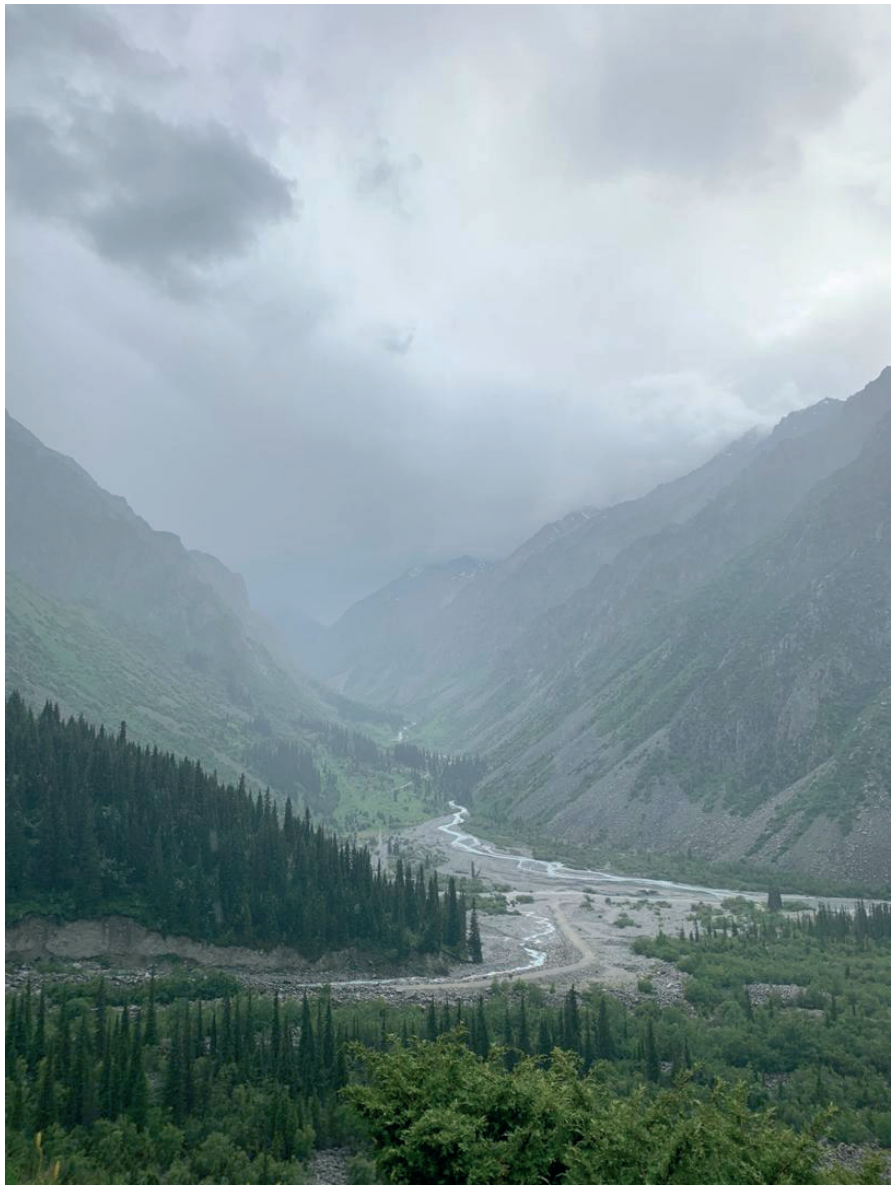

**Ala-Archa gorge, 2020. Aliya Kadyrova, Bishkek, Kyrgyzstan**